Name : _____ Score : _____

Teacher : _____ Date : _____

Single Line Graph Comprehension

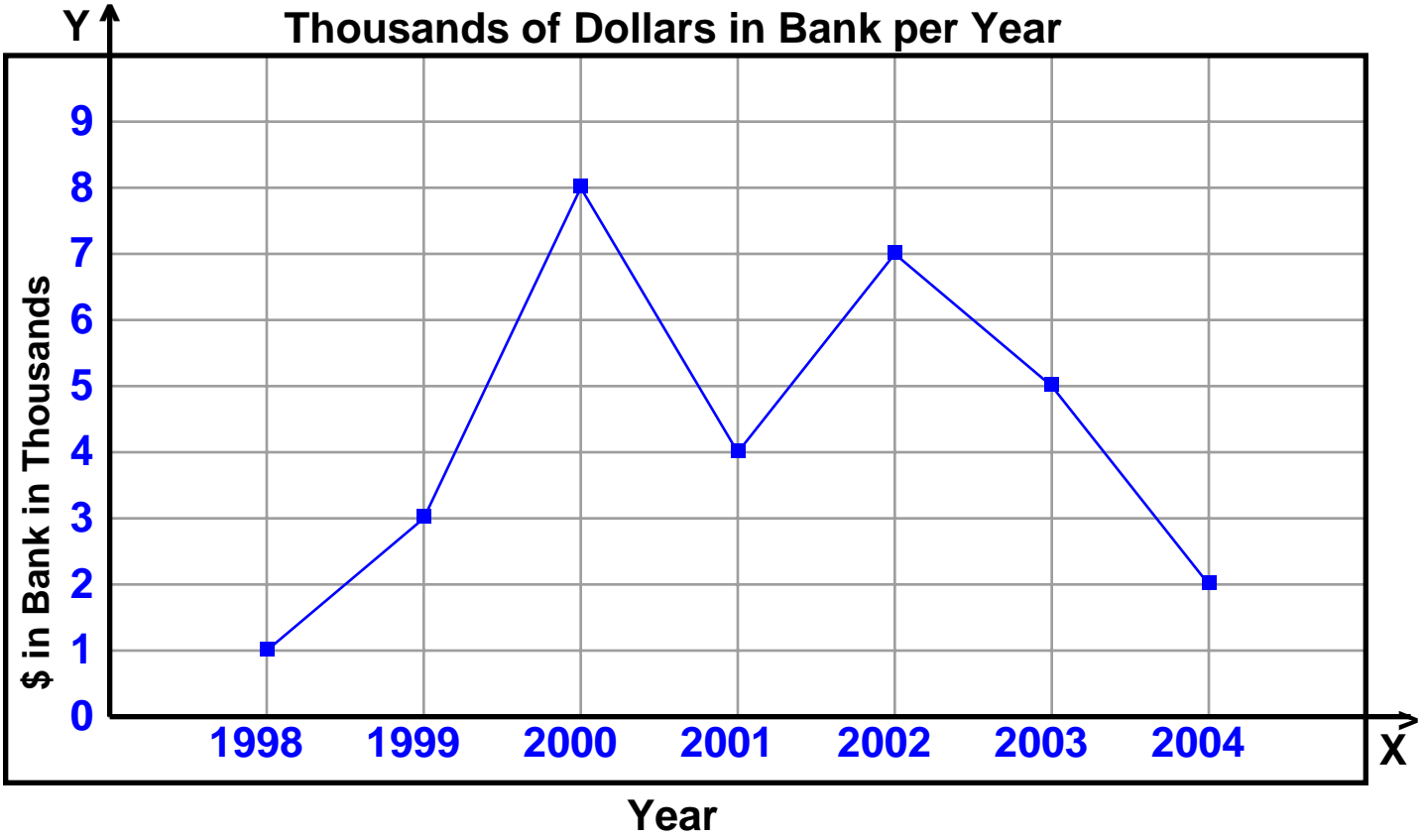

Graph the given information as a line graph.

How much money in dollars were in the bank in 2002 and 1998 in total? _____

How much money in more dollars were in the bank in 2000 than in 1998? _____

How much money in dollars were in the bank in 2000, 2003, and 2001? _____

In 2005, twice the number of dollars were in the bank than from 1998-2004. _____
How much money in thousands of dollars were in the bank in 2005?

Were more dollars in the bank in 1998 or in 2001? _____

Math-Aids.Com
Graph Worksheets

Name : _____ Score : _____

Teacher : _____ Date : _____

Single Line Graph Comprehension

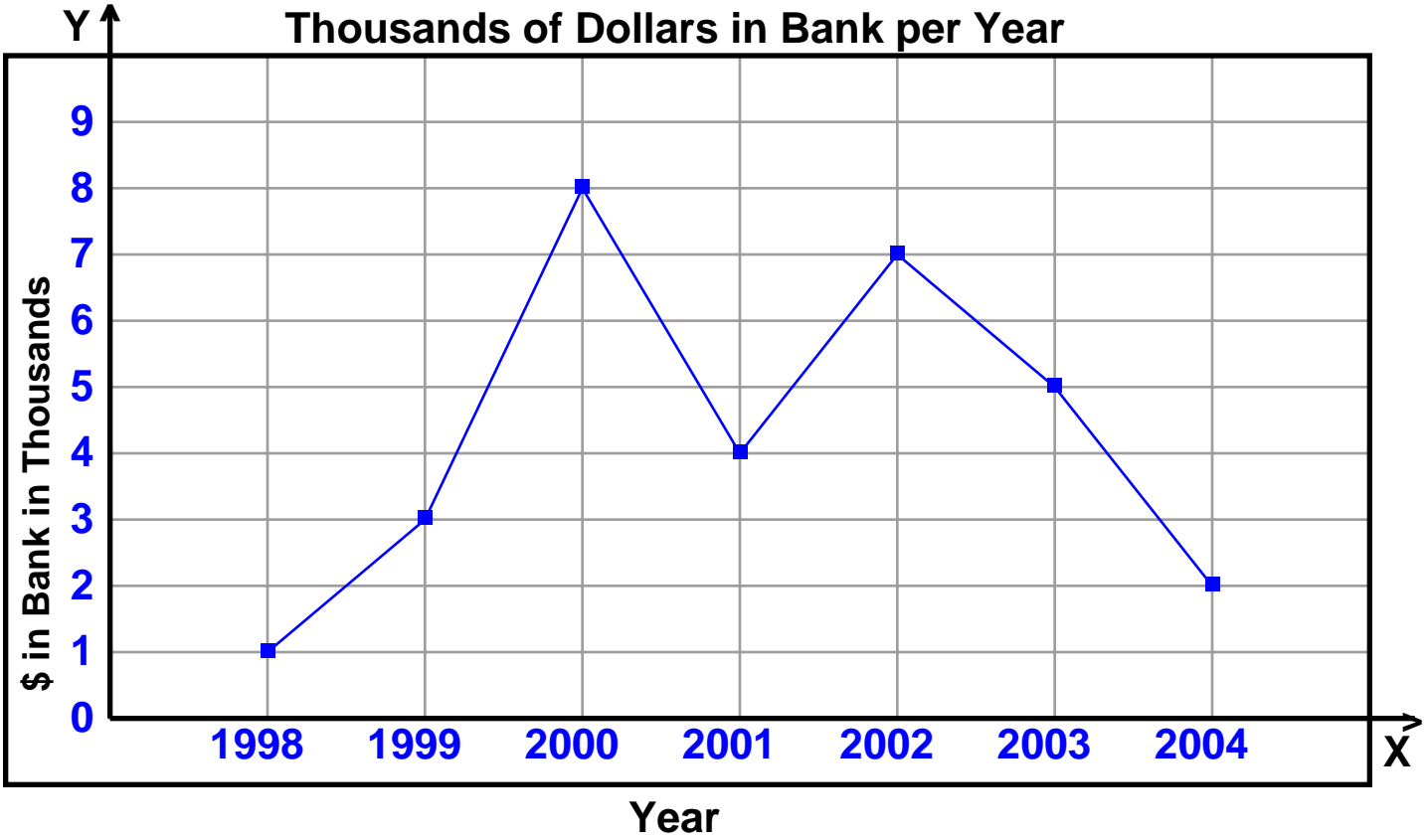

Graph the given information as a line graph.

How much money in dollars were in the bank in 2002 and 1998 in total? 8000

How much money in more dollars were in the bank in 2000 than in 1998? 7000

How much money in dollars were in the bank in 2000, 2003, and 2001? 17000

In 2005, twice the number of dollars were in the bank than from 1998-2004. 60
How much money in thousands of dollars were in the bank in 2005?

Were more dollars in the bank in 1998 or in 2001? 2001

Math-Aids.Com
Graph Worksheets