Name : _____ Score : _____

Teacher : _____ Date : _____

Single Line Graph Comprehension

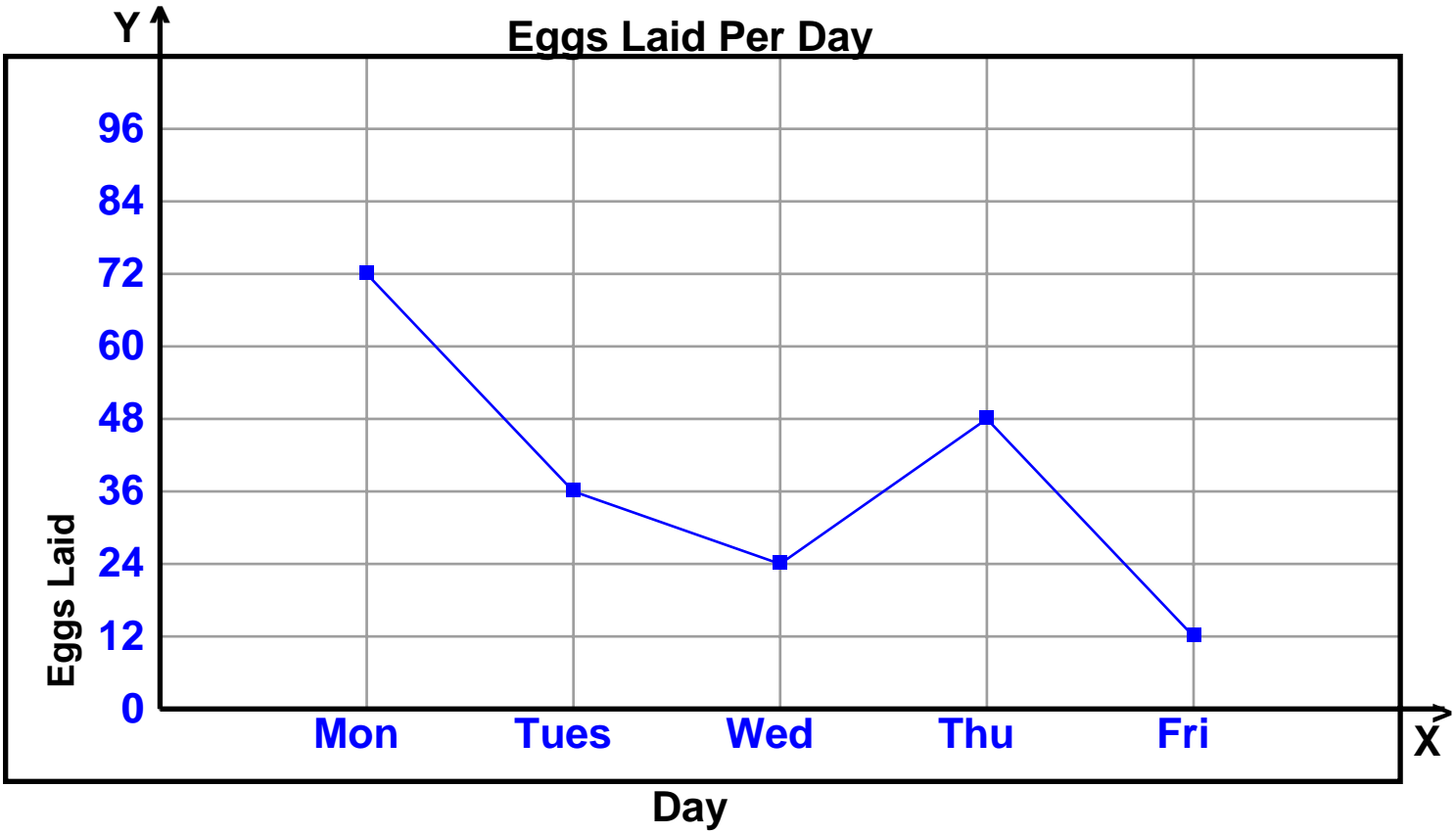

Graph the given information as a line graph.

How many eggs were laid on Mon? _____

How many eggs were laid on Fri? _____

Did the number of eggs laid incr. or decr. between Mon and Tues? _____

Were more eggs laid on Wed or Tues? _____

Which day had the fewest number of eggs laid? _____

Math-Aids.Com
Graph Worksheets

Name : _____ Score : _____

Teacher : _____ Date : _____

Single Line Graph Comprehension

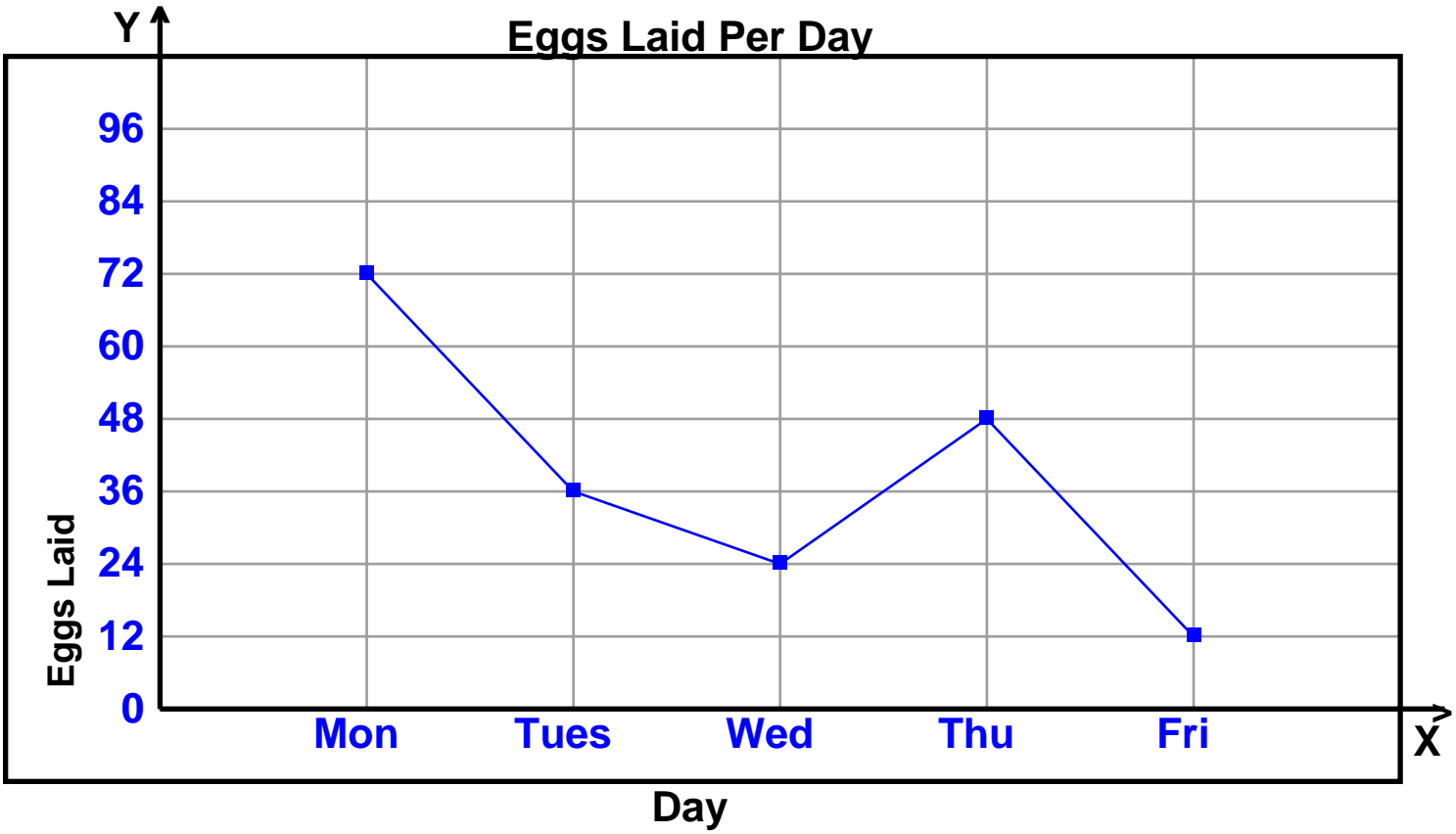

Graph the given information as a line graph.

How many eggs were laid on Mon? ___72___

How many eggs were laid on Fri? ___12___

Did the number of eggs laid incr. or decr. between Mon and Tues? ___Decrease___

Were more eggs laid on Wed or Tues? ___Tues___

Which day had the fewest number of eggs laid? ___Fri___

Math-Aids.Com
Graph Worksheets