Ordering Angles

Aim: I can order angles.

Order these angles from smallest to largest.

1. a)

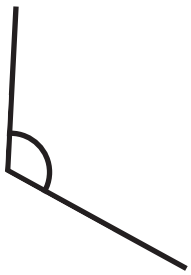

b)

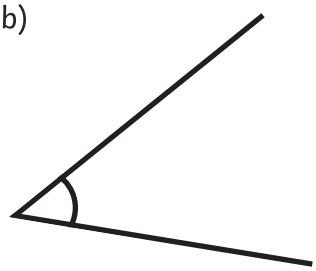

c)

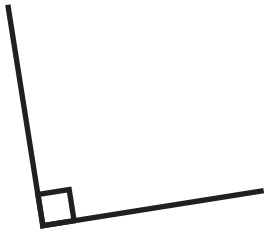

2. a)

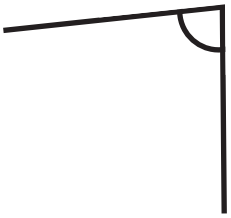

b)

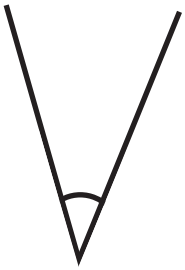

c)

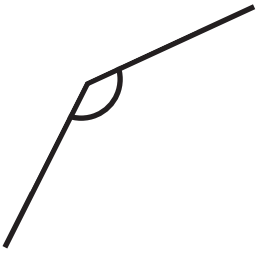

3. a)

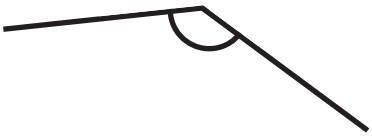

b)

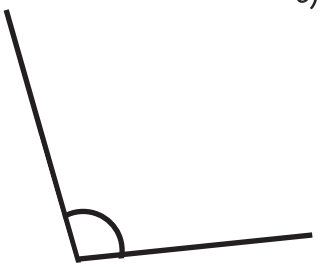

c)

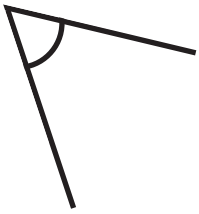

4. a)

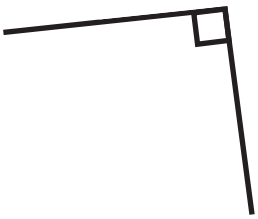

b)

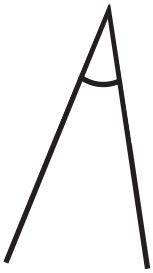

c)

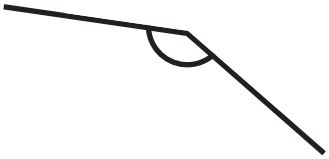

twinkl.co.uk

5. a)

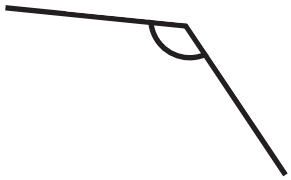

b)

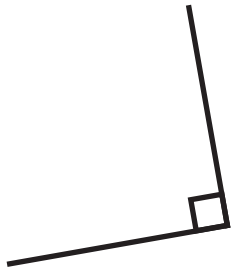

c)

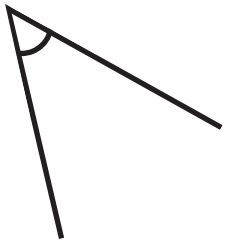

6. a)

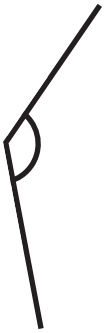

b)

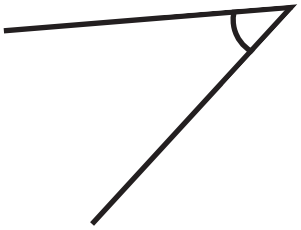

c)

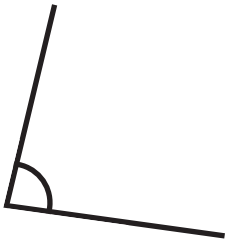

7. a)

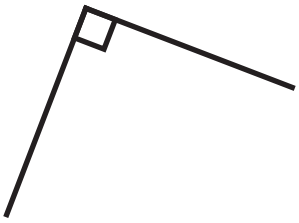

b)

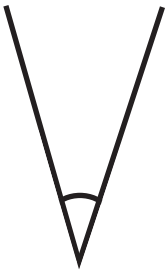

c)

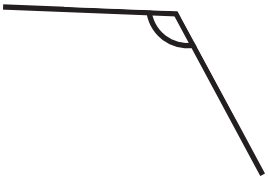

8. a)

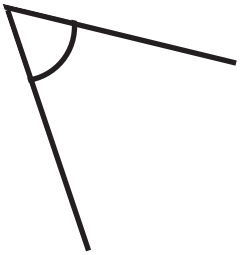

b)

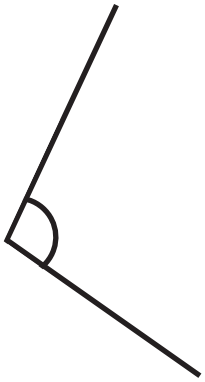

c)

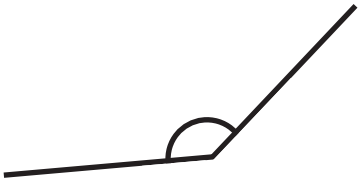

twinkl.co.uk

9. a)

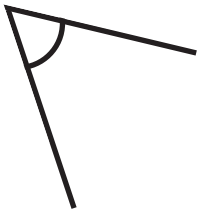

b)

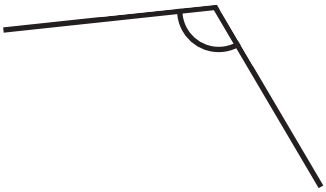

c)

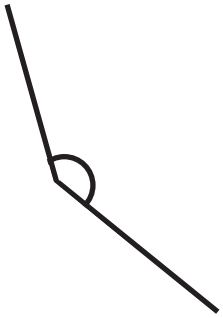

10. a)

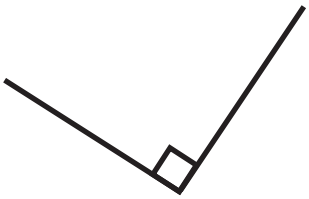

b)

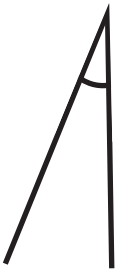

c)

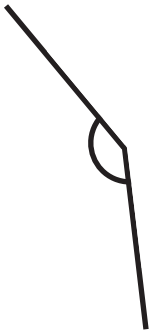

Challenge

Draw three angles in order of size from smallest to largest.

twinkl.co.uk

Ordering Angles **Answers**

1. | b | c | a |
|---|---|---|

2. | b | a | c |
|---|---|---|

3. | c | b | a |
|---|---|---|

4. | b | a | c |
|---|---|---|

5. | c | b | a |
|---|---|---|

6. | b | c | a |
|---|---|---|

7. | b | a | c |
|---|---|---|

8. | a | b | c |
|---|---|---|

9. | a | c | b |
|---|---|---|

10. | b | a | c |
|---|---|---|

twinkl.co.uk

Ordering Angles

Aim: I can order angles.

Order these angles from smallest to largest. Write them in the right order in the boxes.

1. a)

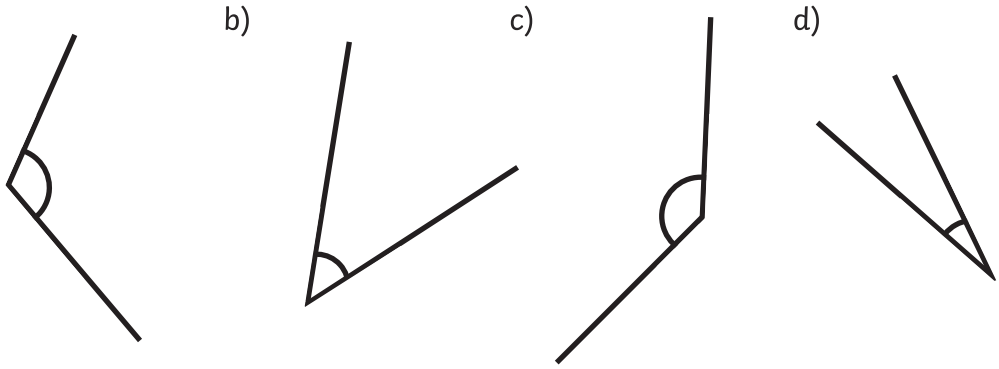

b) c) d)

2. a)

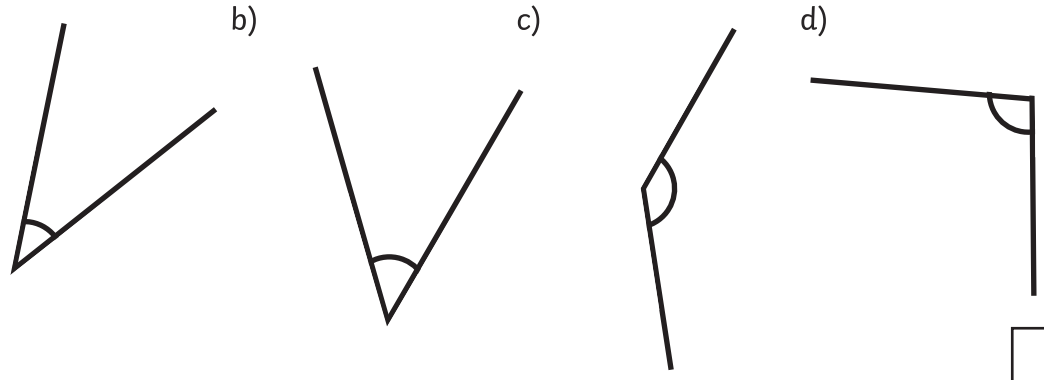

b) c) d)

3. a)

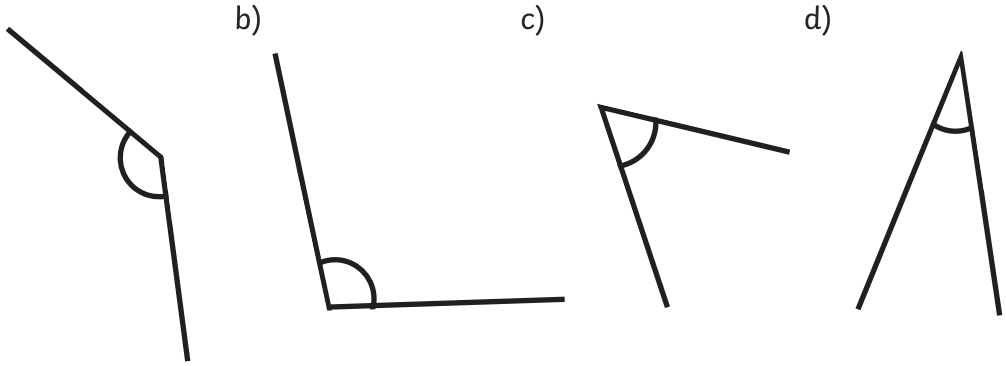

b) c) d)

4. a)

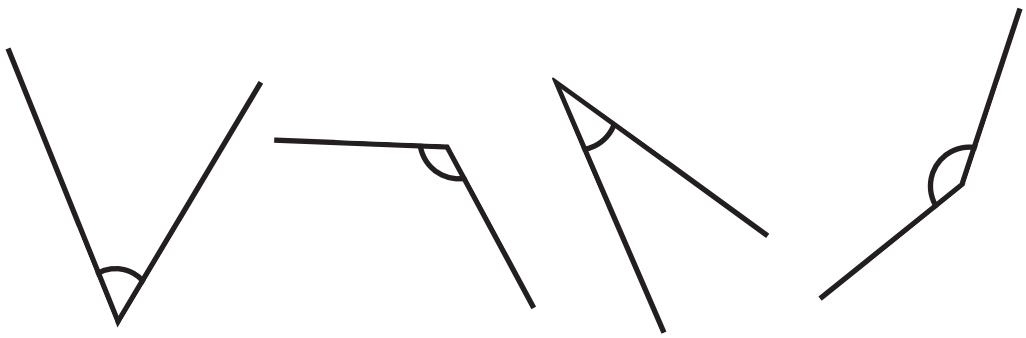

b) c) d)

twinkl.co.uk

5. a)

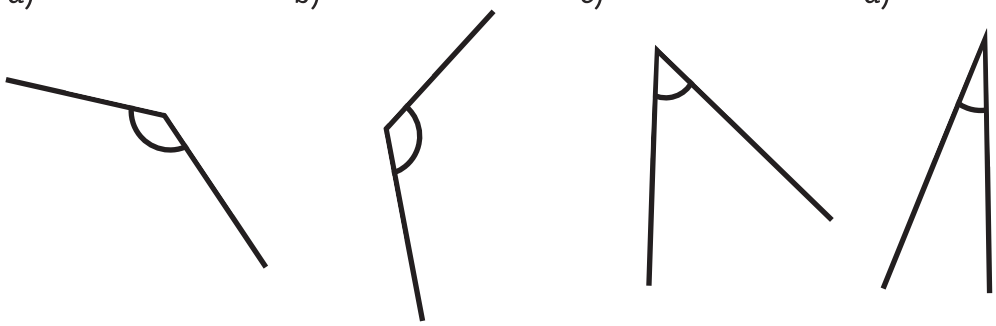

b) c) d)

6. a)

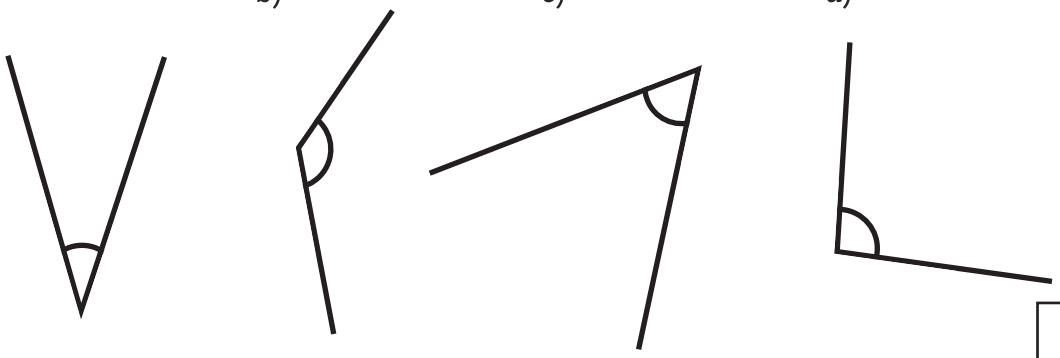

b) c) d)

7. a)

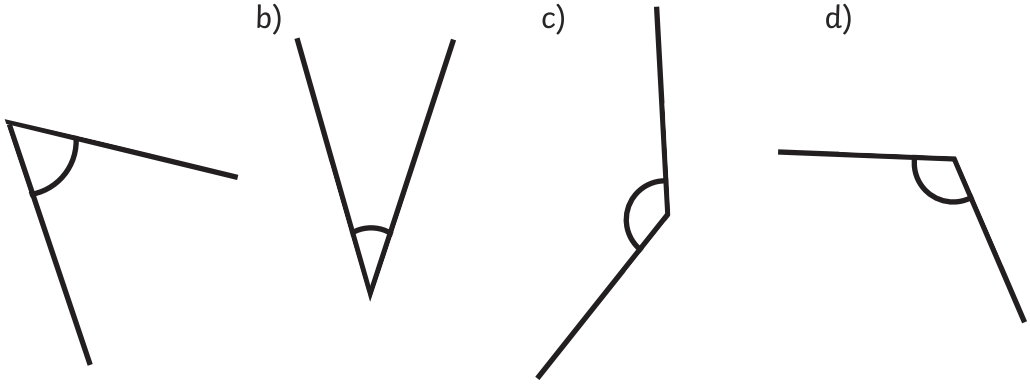

b) c) d)

8. a)

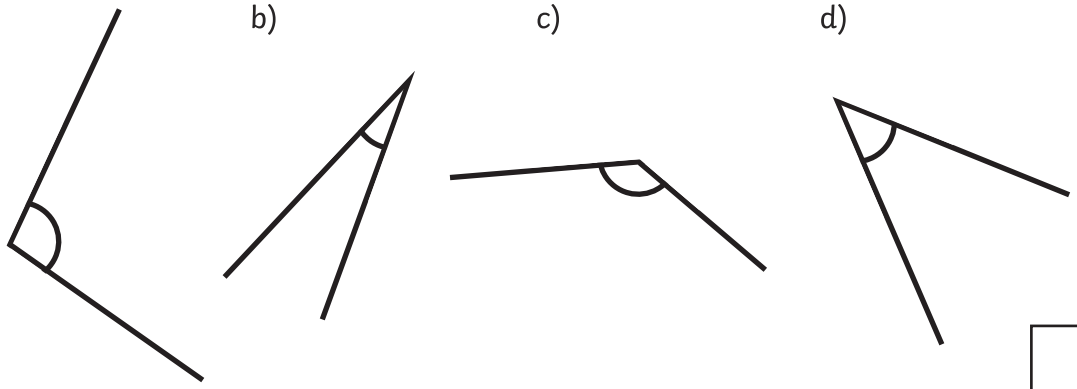

b) c) d)

twinkl.co.uk

9. a)

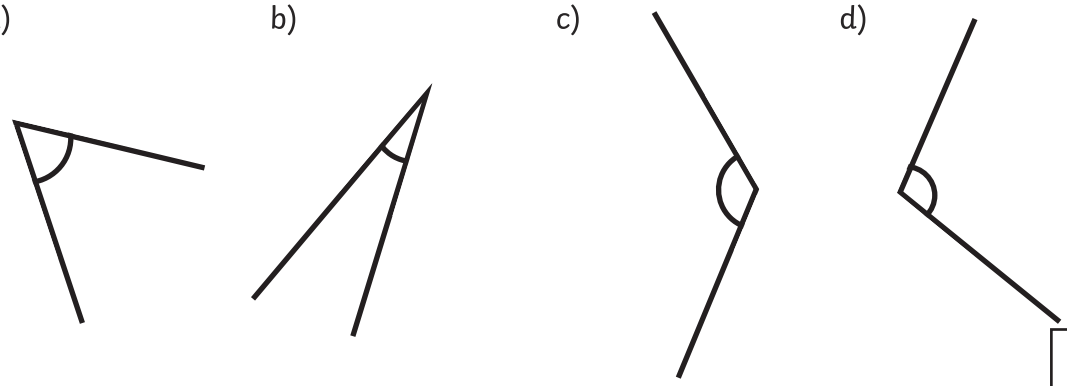

b) c) d)

10. a)

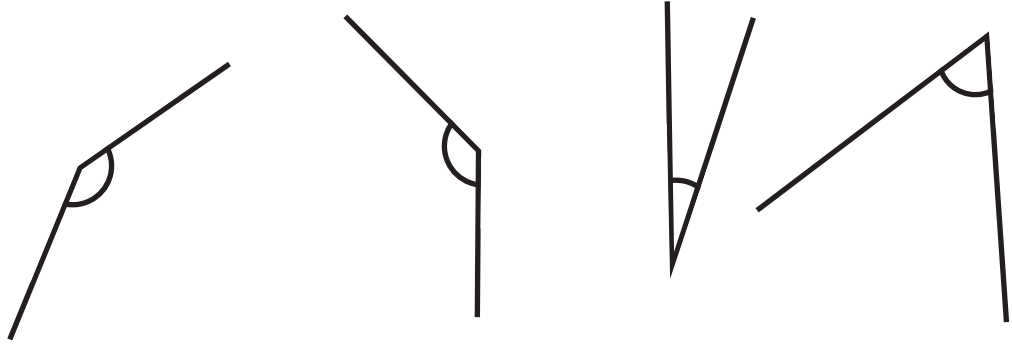

b) c) d)

twinkl.co.uk

Ordering Angles **Answers**

1. | d | b | a | c |
|---|---|---|---|

2. | a | b | d | c |
|---|---|---|---|

3. | d | c | b | a |
|---|---|---|---|

4. | c | a | b | d |
|---|---|---|---|

5. | d | c | b | a |
|---|---|---|---|

6. | a | c | d | b |
|---|---|---|---|

7. | b | a | d | c |
|---|---|---|---|

8. | b | d | a | c |
|---|---|---|---|

9. | b | a | d | c |
|---|---|---|---|

10. | c | d | b | a |
|---|---|---|---|

twinkl.co.uk

Ordering Angles

Aim: I can order angles.

Order these angles from smallest to largest. In each question, draw an angle 'e' to go in the place marked 'e' in the answer box.

1. a)

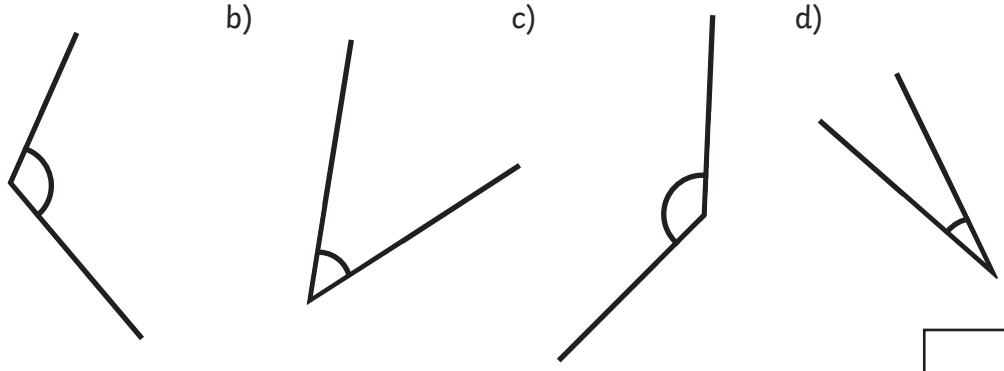

b) c) d) e)

		e		

2. a)

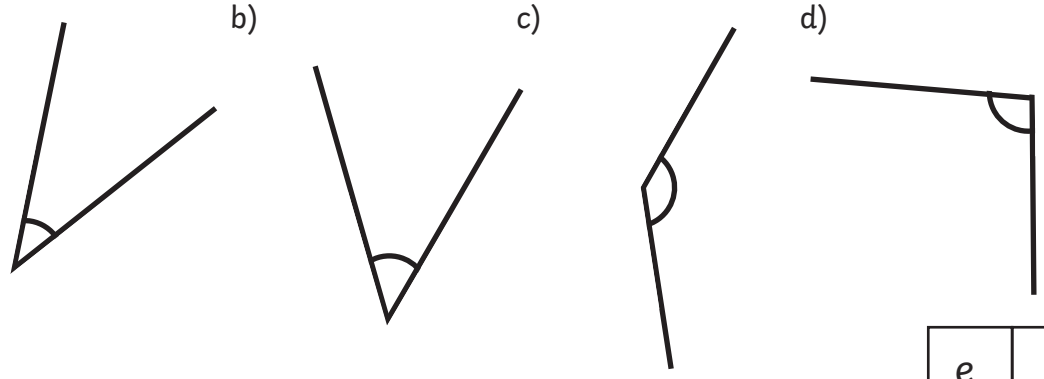

b) c) d) e)

e				

3. a)

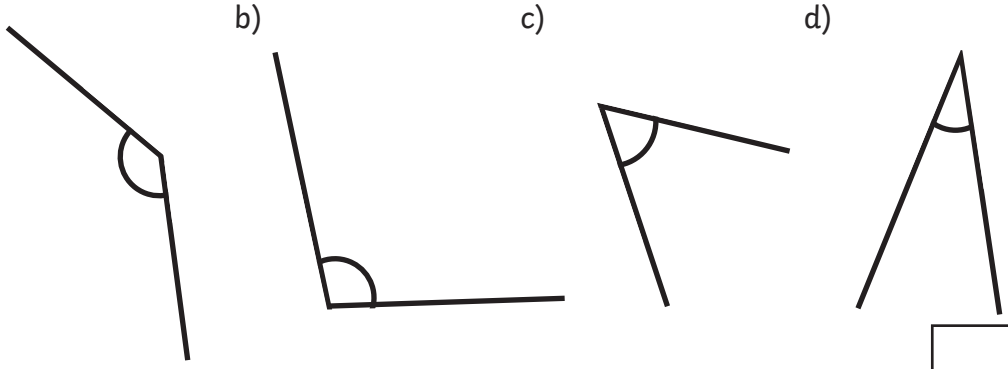

b) c) d) e)

				e

4. a)

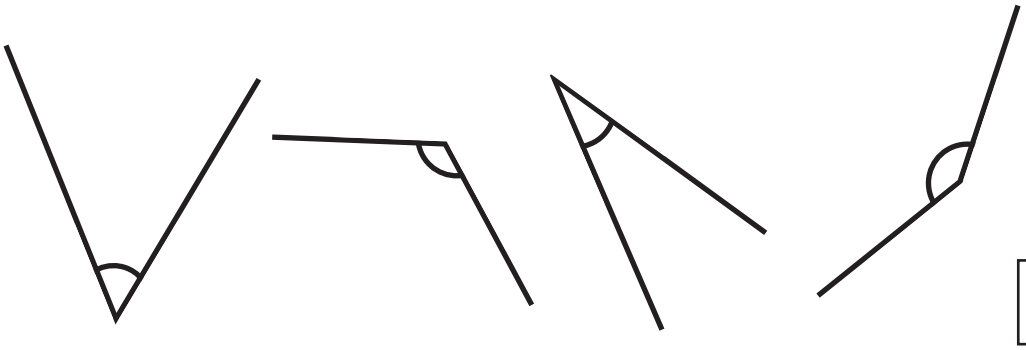

b) c) d) e)

		e		

twinkl.co.uk

5. a)

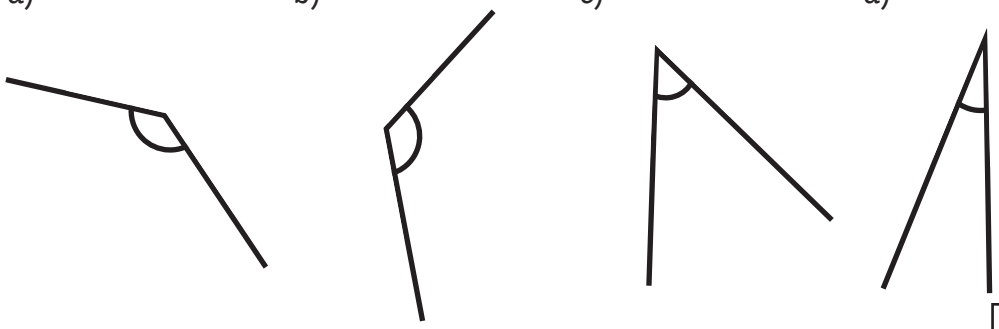

b) c) d) e)

	e			

6. a)

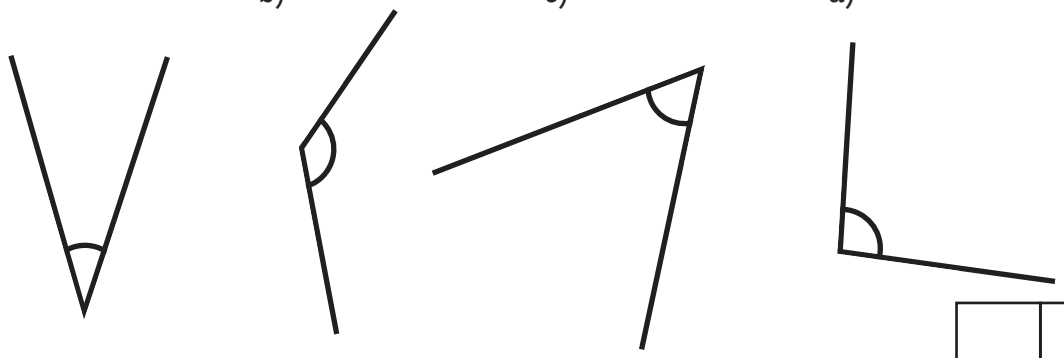

b) c) d) e)

				e

7. a)

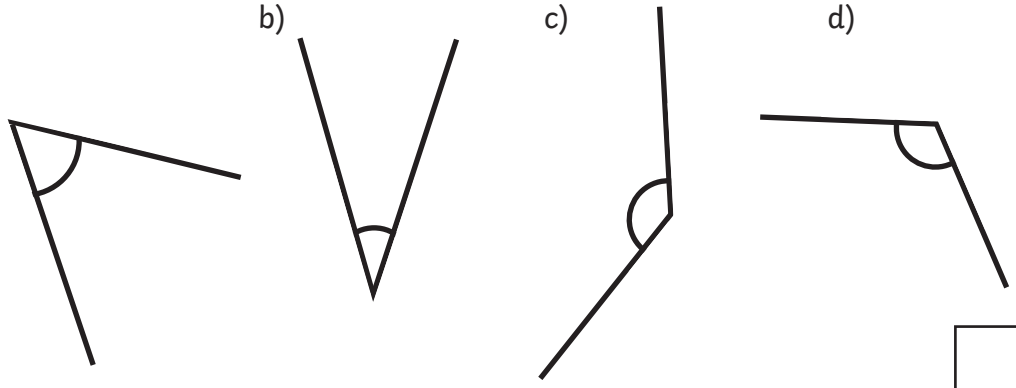

b) c) d) e)

	e			

8. a)

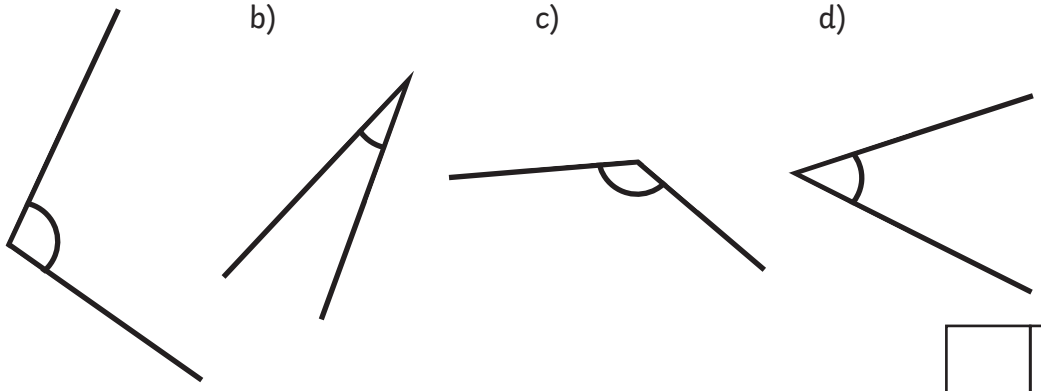

b) c) d) e)

			e	

twinkl.co.uk

9. a)

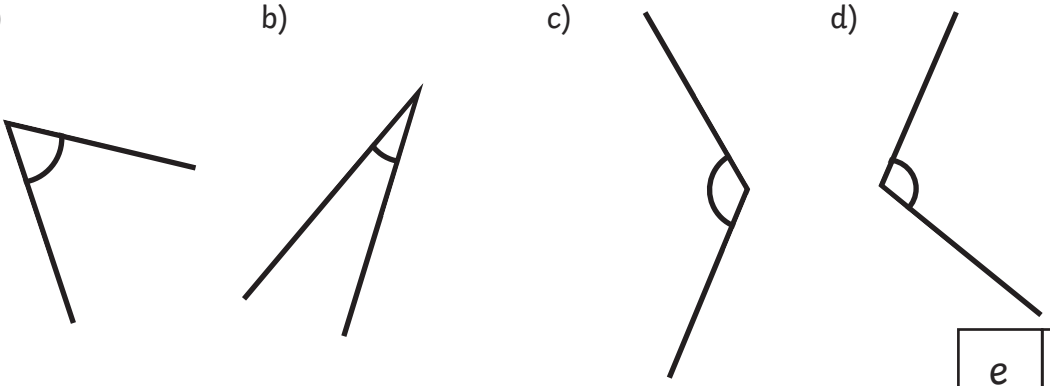

b) c) d) e)

e				

10. a)

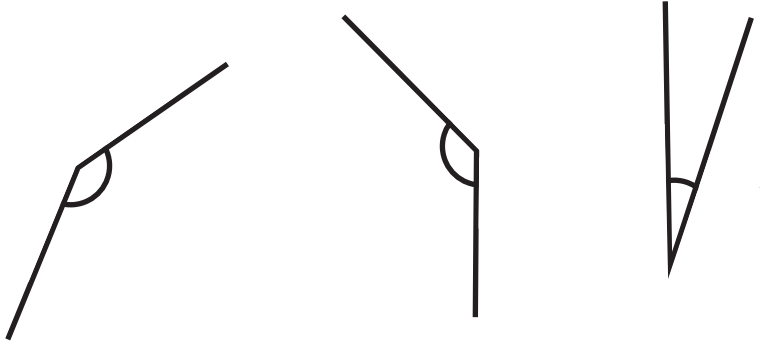

b) c) d) e)

			e	

Challenge

Draw four angles in order of size from smallest to largest.

twinkl.co.uk

Ordering Angles **Answers**

1.

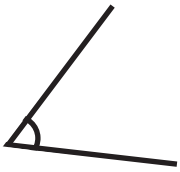

d	b	e	a	c

2.

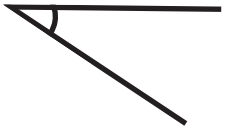

e	a	b	d	c

3.

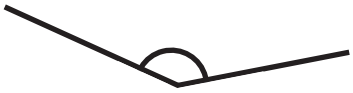

d	c	b	a	e

4.

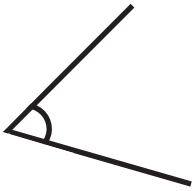

c	a	e	b	d

5.

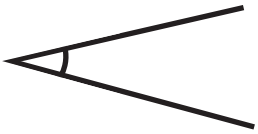

d	e	c	b	a

6.

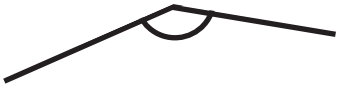

a	c	d	b	e

7.

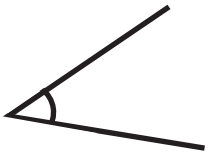

b	e	a	d	c

8.

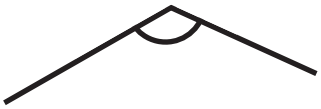

b	d	a	e	c

9.

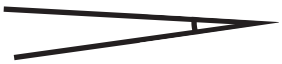

e	b	a	d	c

10.

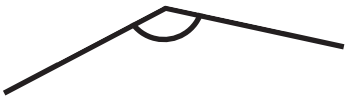

c	d	b	e	a

twinkl.co.uk